LO: To solve problems involving addition and subtraction
16.11.21

1. Write two numbers that are **greater than** 20 to make this subtraction correct.

☐ − ☐ = 2

2. Write the number in the box to make this correct.

60 − 40 = 20 + ☐

3. Write six **different** numbers to make these sums correct.

☐ + ☐ = 27

☐ + ☐ = 27

☐ + ☐ = 27

4. The strawberry weighs 24 grams.

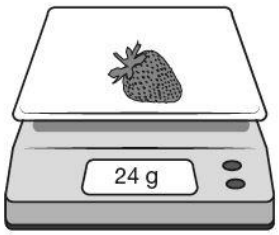

The strawberry and tomato together weigh 69 grams.

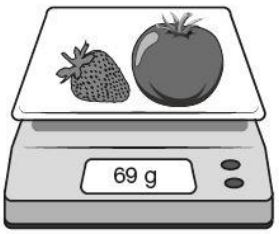

What does the tomato weigh? _____ g

5.

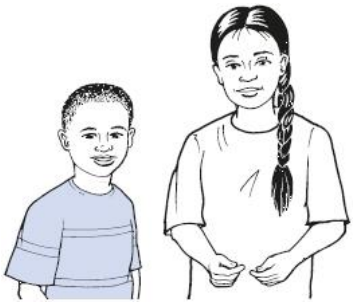

When Desi is 4 years old, Sita is 10

When Desi is 9 years old, how old will Sita be?

_____ years

6.

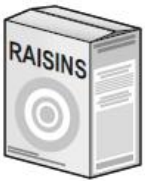

Sita has 80 raisins.
She gives 27 to Ben.
She gives 19 to Amy.

How many raisins does Sita have left?

Show your working

raisins

7. Ben has 7 bags of grapes. Each bag has 10 grapes.

Ben gives 28 grapes to his friends.

How many grapes does he have **left**?

Show your working

grapes

8. Scrooge enters the Inn.

There are 36 people inside the Inn when Scrooge arrives.

When they see Scrooge, 19 people decide to leave.

While Scrooge is eating, 12 people come into the Inn.

Before Scrooge leaves, a further 15 people leave the Inn.

How many people are inside the Inn when Scrooge leaves?

Show your working

people

9. It is Christmas Day. Scrooge decides to give money to charity. He has £100.

He gives £23 to the Salvation Army

He gives £27 to the Homeless

He gives £19 to the Foodbank

He gives £24 to the local care home.

How much money does Scrooge have left?