30.3.2020

L.O. round numbers to 10 and 100

Which multiple of 10 is 16 closer to?
We need to look at the Ones.

Remember this rounding rhyme!

1, 2, 3, 4

Round DOWN to the ten before!

10	11	12	13	14	15	16	17	18	19	20

5, 6, 7, 8, 9

Round UP to the next ten on the number line.

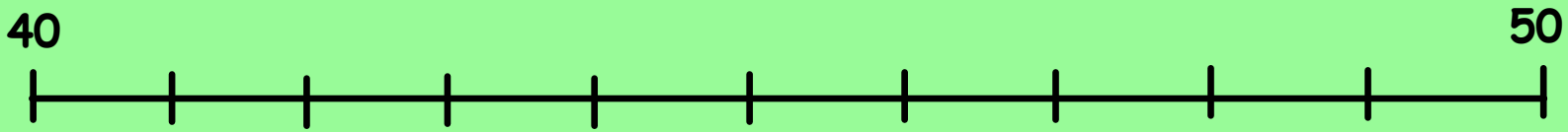

T O

46

Look at the ones and remember the rhyme!!

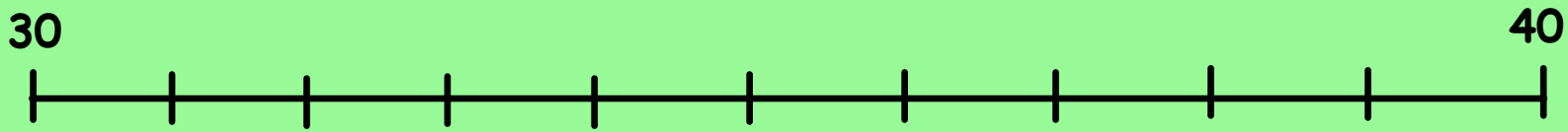

T O

33

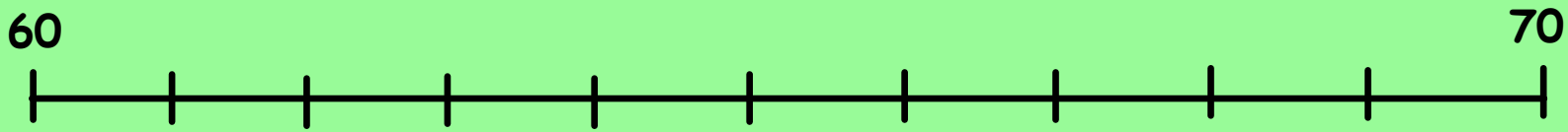

T O

67

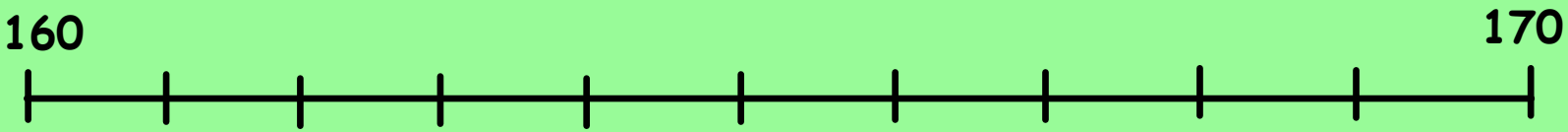

H T O

168

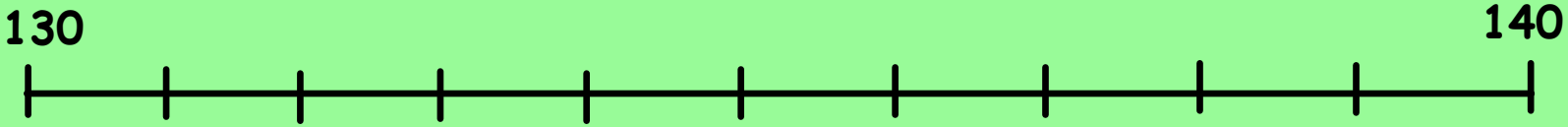

H T O

132

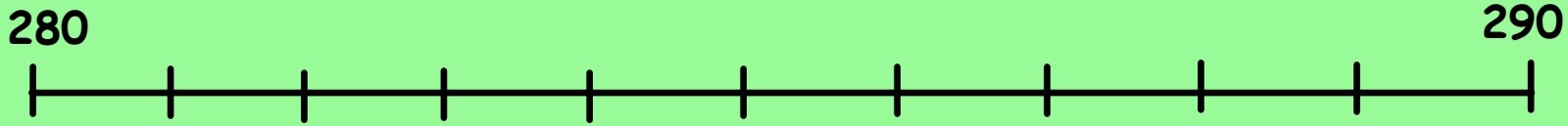

H T O

283

28

132

35

281

39

Which multiple of 10 is it closer to?

Which multiples of 10 are these numbers between?

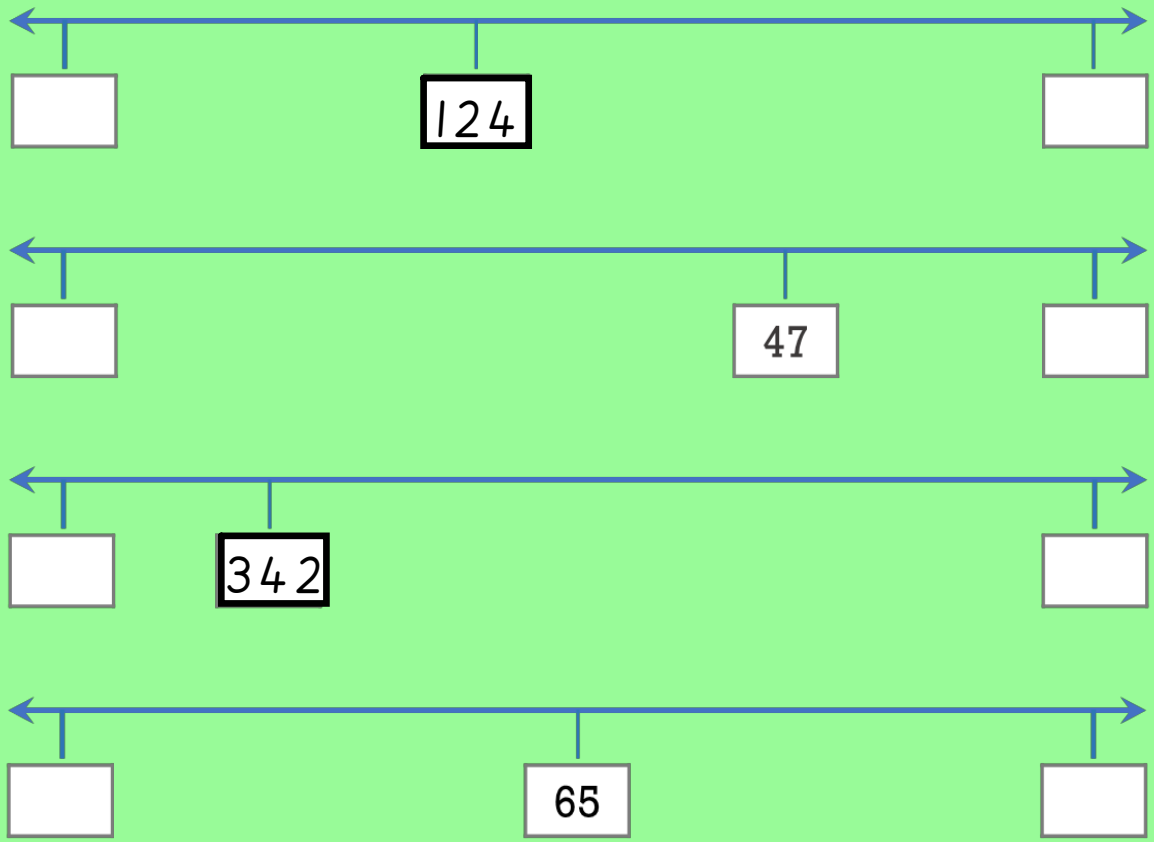

CLASSROOM Secrets
© Classroom Secrets Limited 2018

True or false?

391 to the nearest 10 is 400

225 223 217 231 229 233

Rounds to 220	Round to 230

Which multiple of 100 is 163 closer to?
We need to look at the Tens.
Remember this rounding rhyme!

10, 20, 30, 40

Round DOWN to the hundred before!

100	110	120	130	140	150	160	170	180	190	200

50, 60, 70, 80, 90

Round UP to the next hundred on the number line.

H T O

49

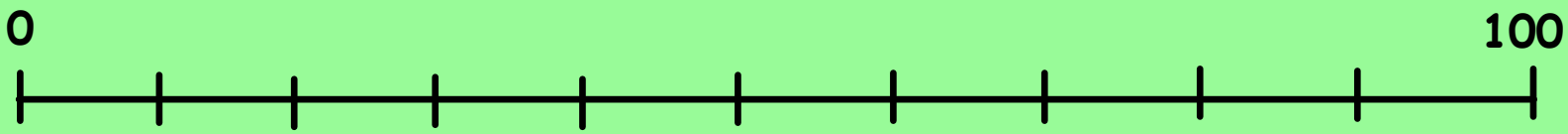

Sometimes the nearest 100 is 0.

H T O

133

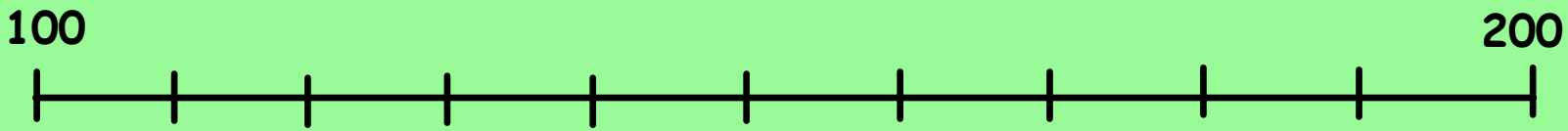

H T O

275

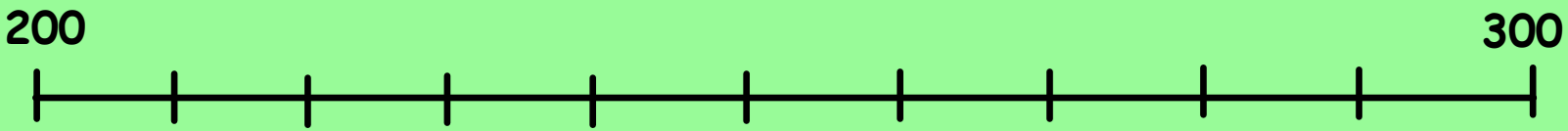

H T O

979

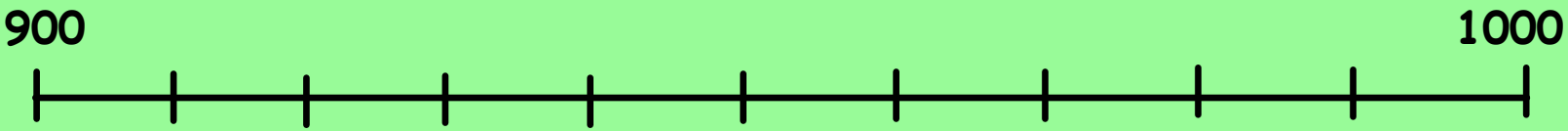

Sometimes the nearest 100 is 1000.

Which multiple of 100 lies on either side of the middle number?

300	356	400
	194	
	610	
	990	

SSROOM Secrets
assroom Secrets Limited 2018

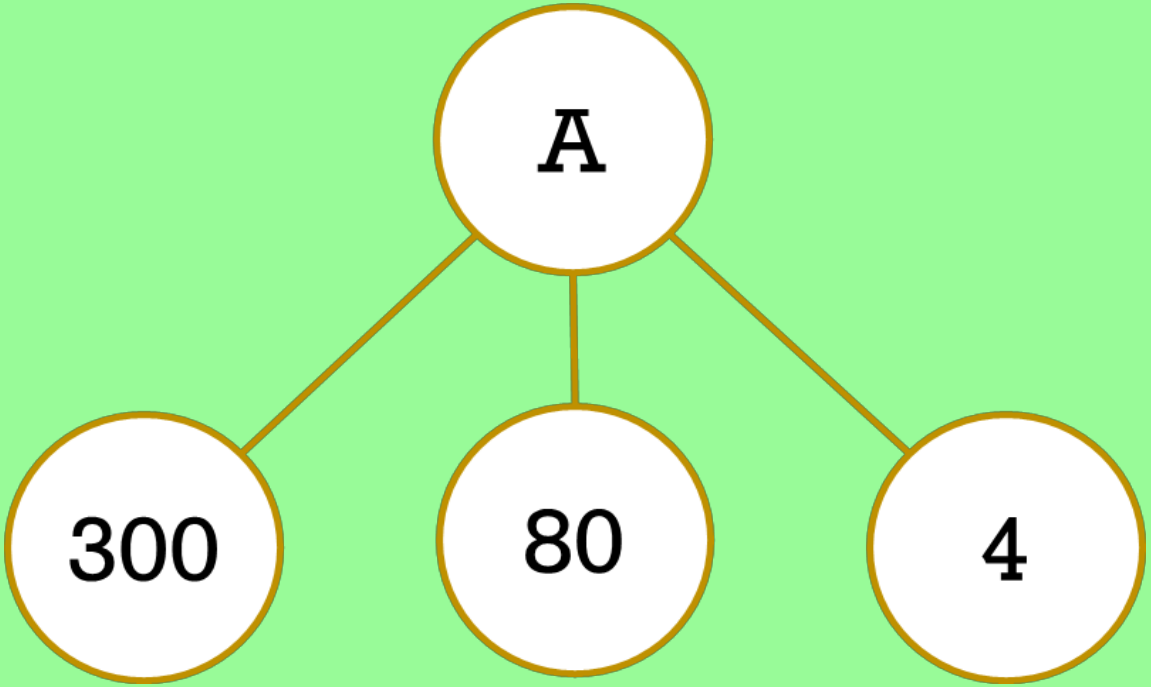

Round the number represented below to the nearest 10 and 100.

< or >

471 rounded to the nearest 10		421 rounded to the nearest 100